hand2mind

teach@home

Math Activities

Grade 4, Week 11

Symmetry and Patterns

Day	Topic	Pages
Day 1	Line Symmetry Part 1	2–3
Day 2	Line Symmetry Part 2	4–5
Day 3	Symmetrical Figures Part 1	6–7
Day 4	Symmetrical Figures Part 2	8–9
Day 5	Repeating Patterns	10–11

The Answer Key for this week's lessons can be found at:

Printable
Answer Key
hand2mind-link.com/M4-AK-W11

Permission is granted for limited reproduction of pages for in-home use and not for resale.

© hand2mind, Inc.

Day 1

Watch the
Day 1 Lesson
hand2mind-link.com/M4W11D1

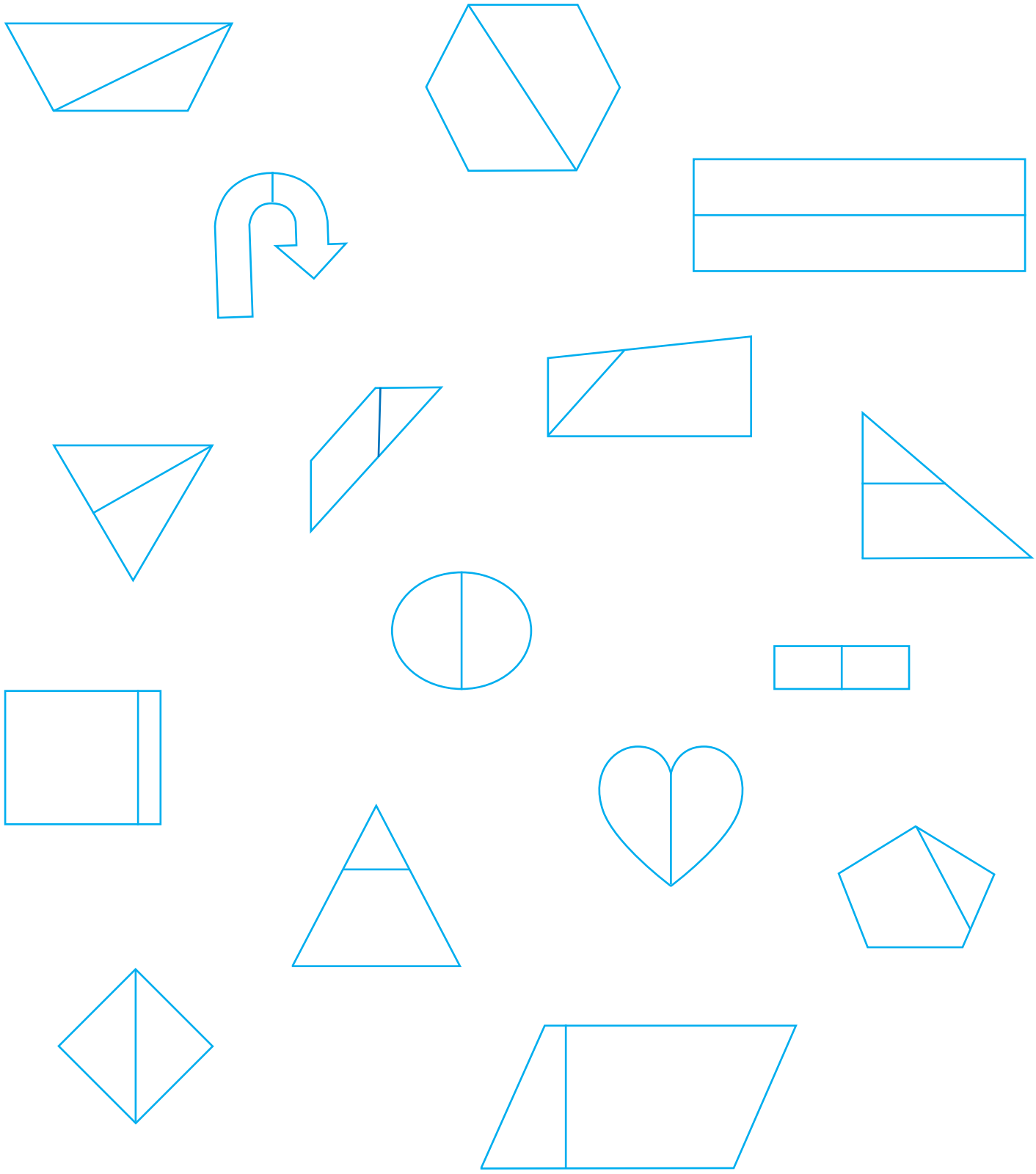

Circle each shape with a line of symmetry through it.

Day 1 (continued)

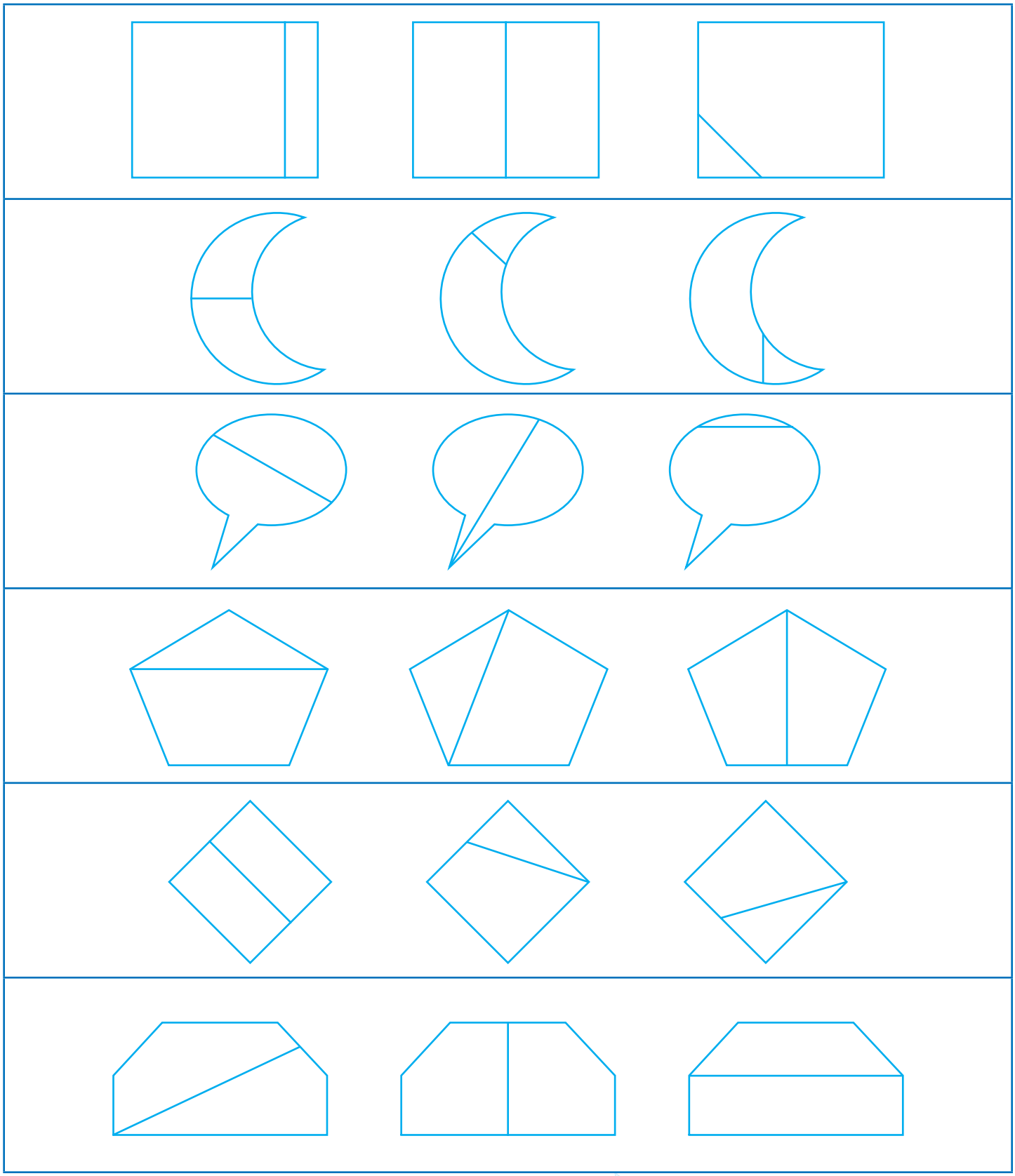

Circle the image in each row which shows a line of symmetry for the shape.

Day 2

Watch the
Day 2 Lesson
hand2mind-link.com/M4W11D2

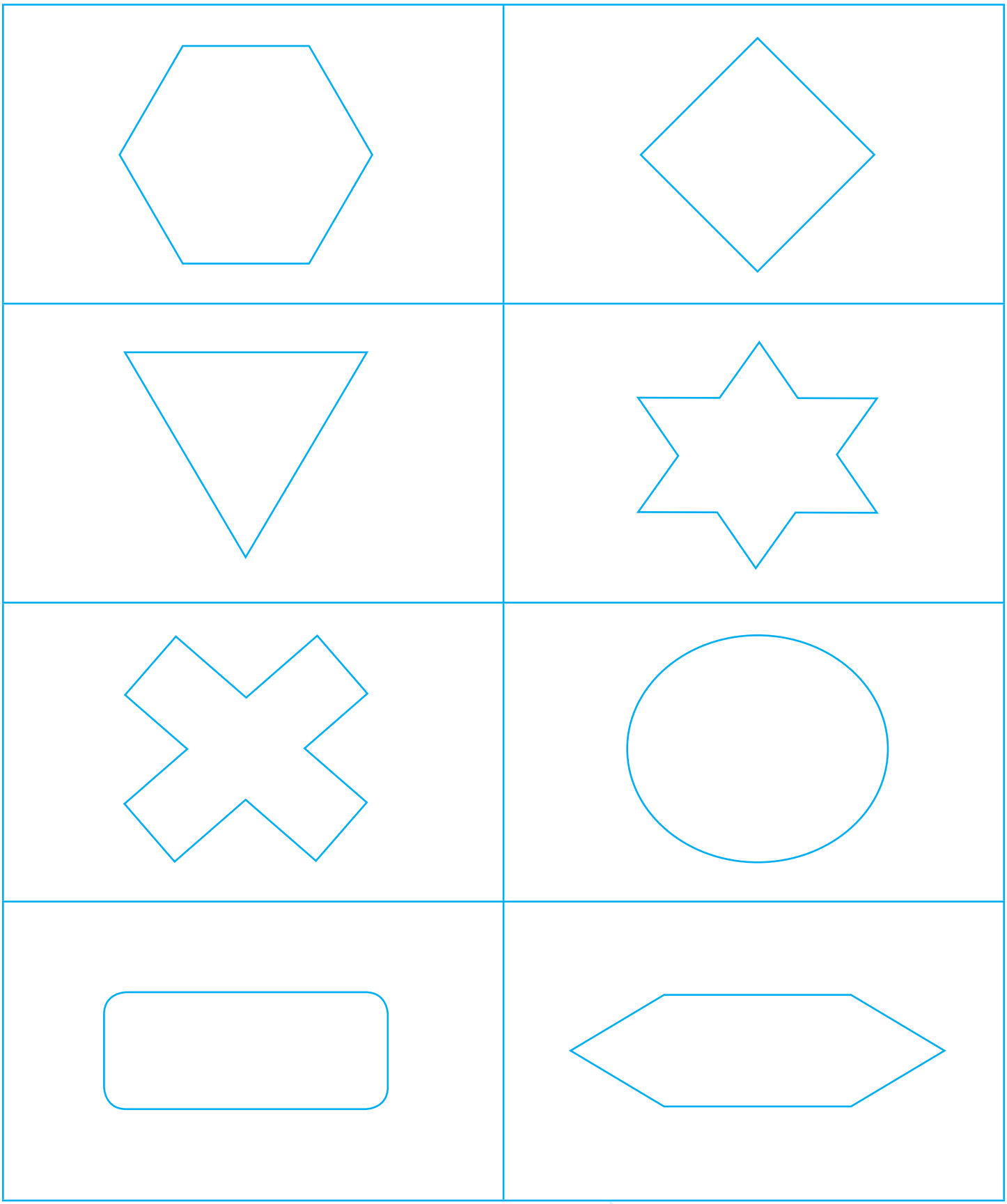

Draw 2 lines of symmetry in each shape below.

Day 2 (continued)

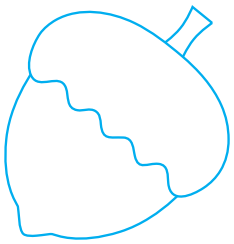

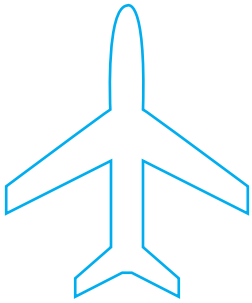

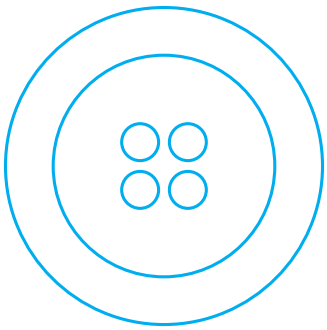

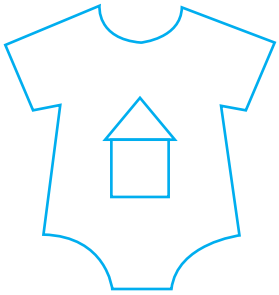

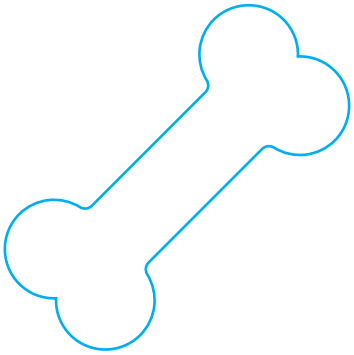

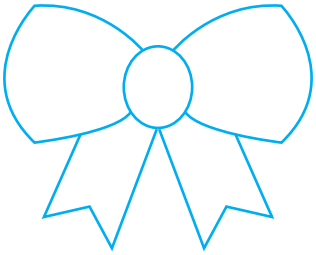

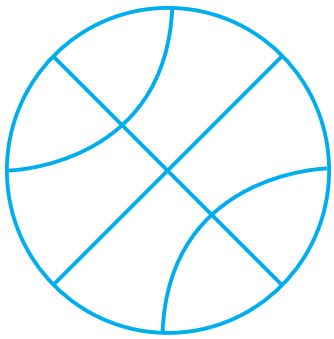

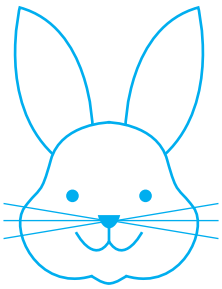

Draw a line of symmetry in each real-world item below.

Day 3

Watch the
Day 3 Lesson
hand2mind-link.com/M4W11D3

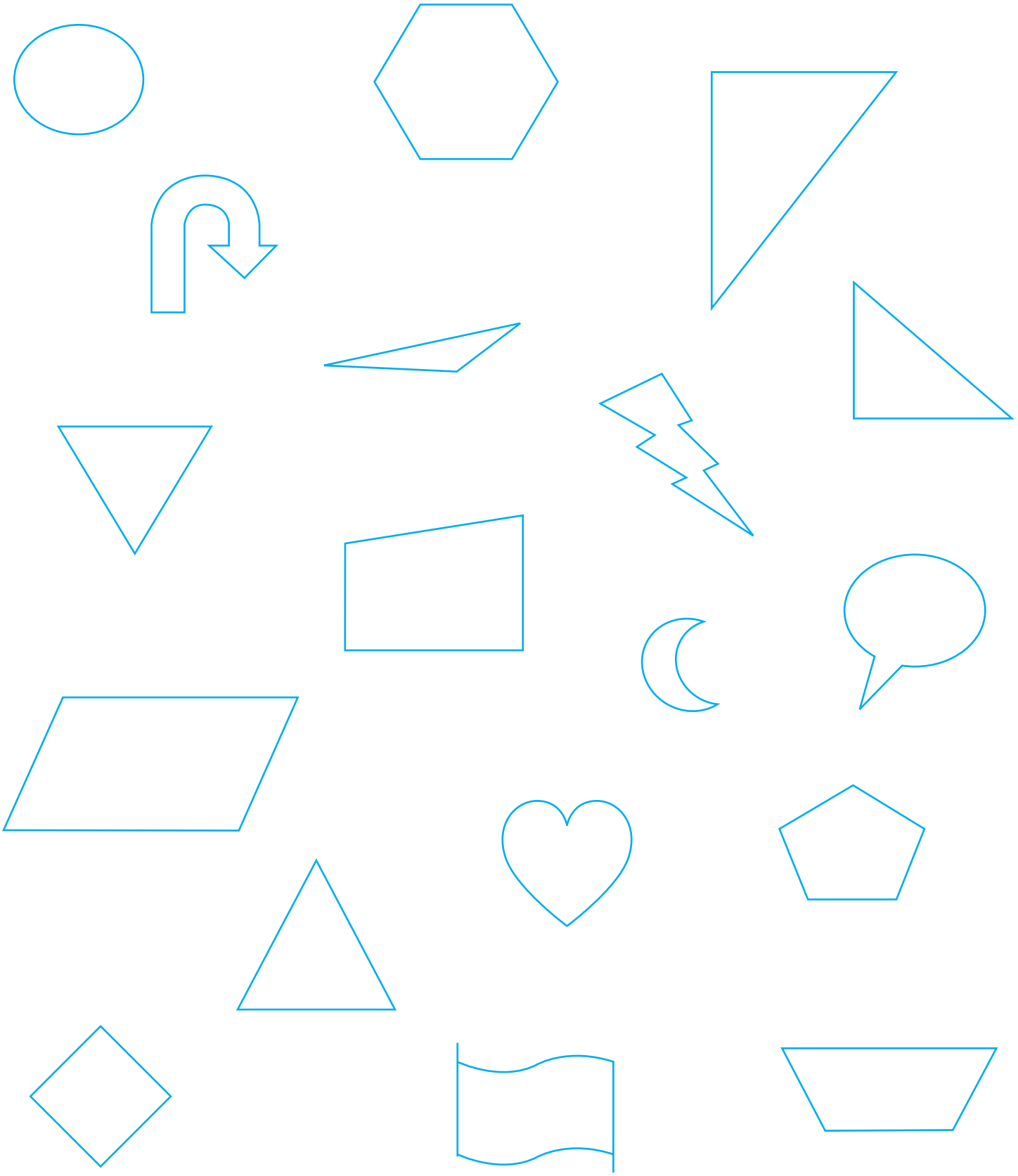

Circle the shapes below which do not have any lines of symmetry.

Day 3 (continued)

1.

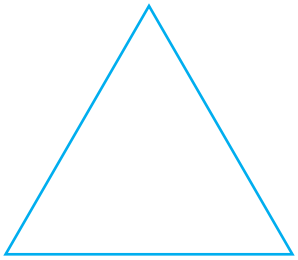

How many lines of symmetry are there in an equilateral triangle? Draw the lines on the triangle below.

There are _____ lines of symmetry in an equilateral triangle.

2.

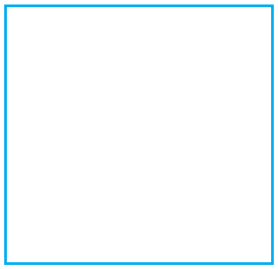

How many lines of symmetry are there in a square? Draw the lines on the square below.

There are _____ lines of symmetry in a square.

3.

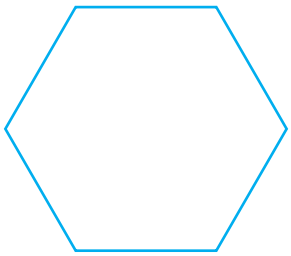

How many lines of symmetry are there in a hexagon? Draw the lines on the hexagon below.

There are _____ lines of symmetry in a hexagon.

4. What pattern do you notice? *Hint: compare the number of sides and the number of lines of symmetry.*

_____

_____

_____

_____

Day 4

Watch the
Day 4 Lesson
hand2mind-link.com/M4W11D4

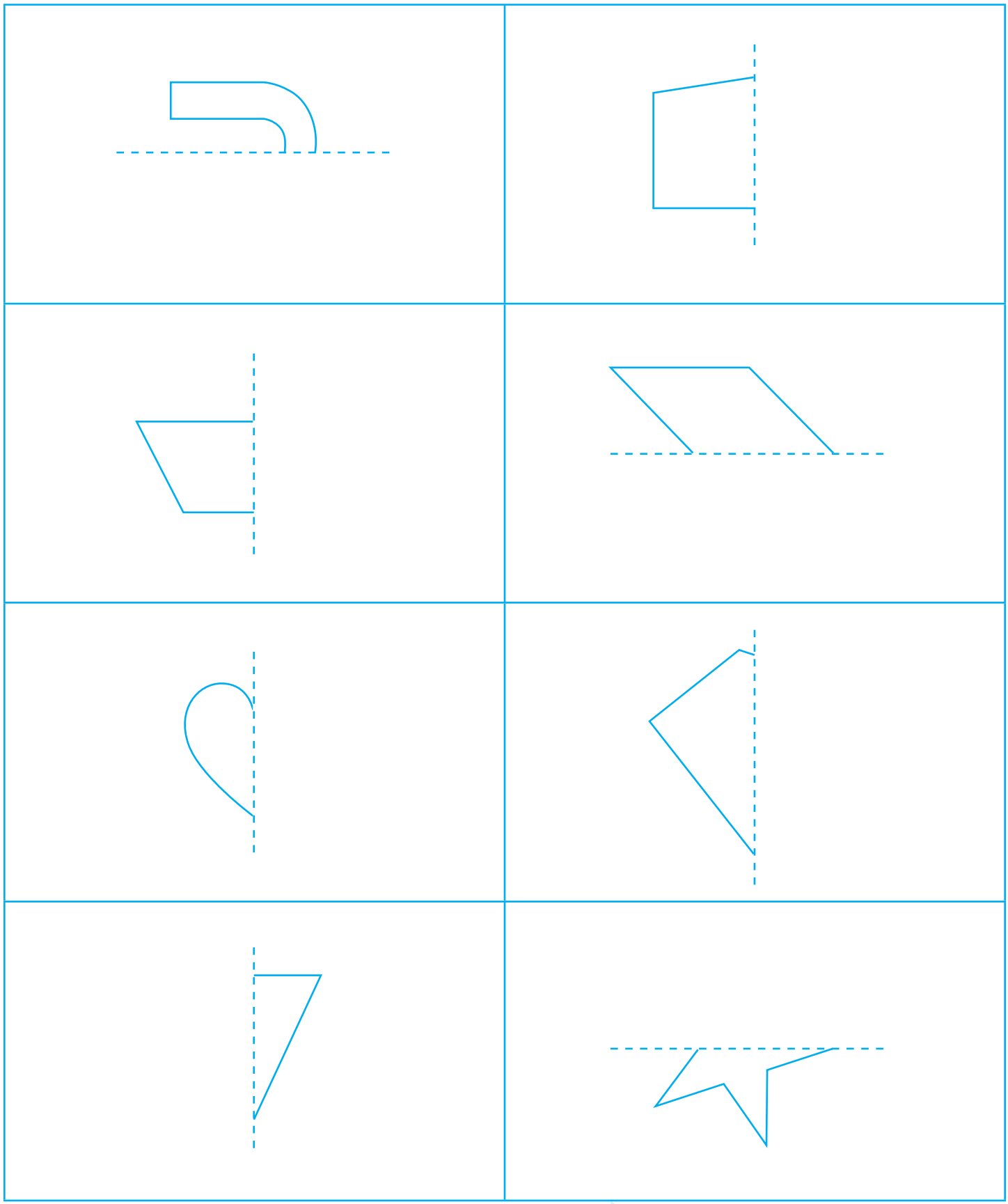

Draw the rest of the shape given the line of symmetry below.

Day 4 (continued)

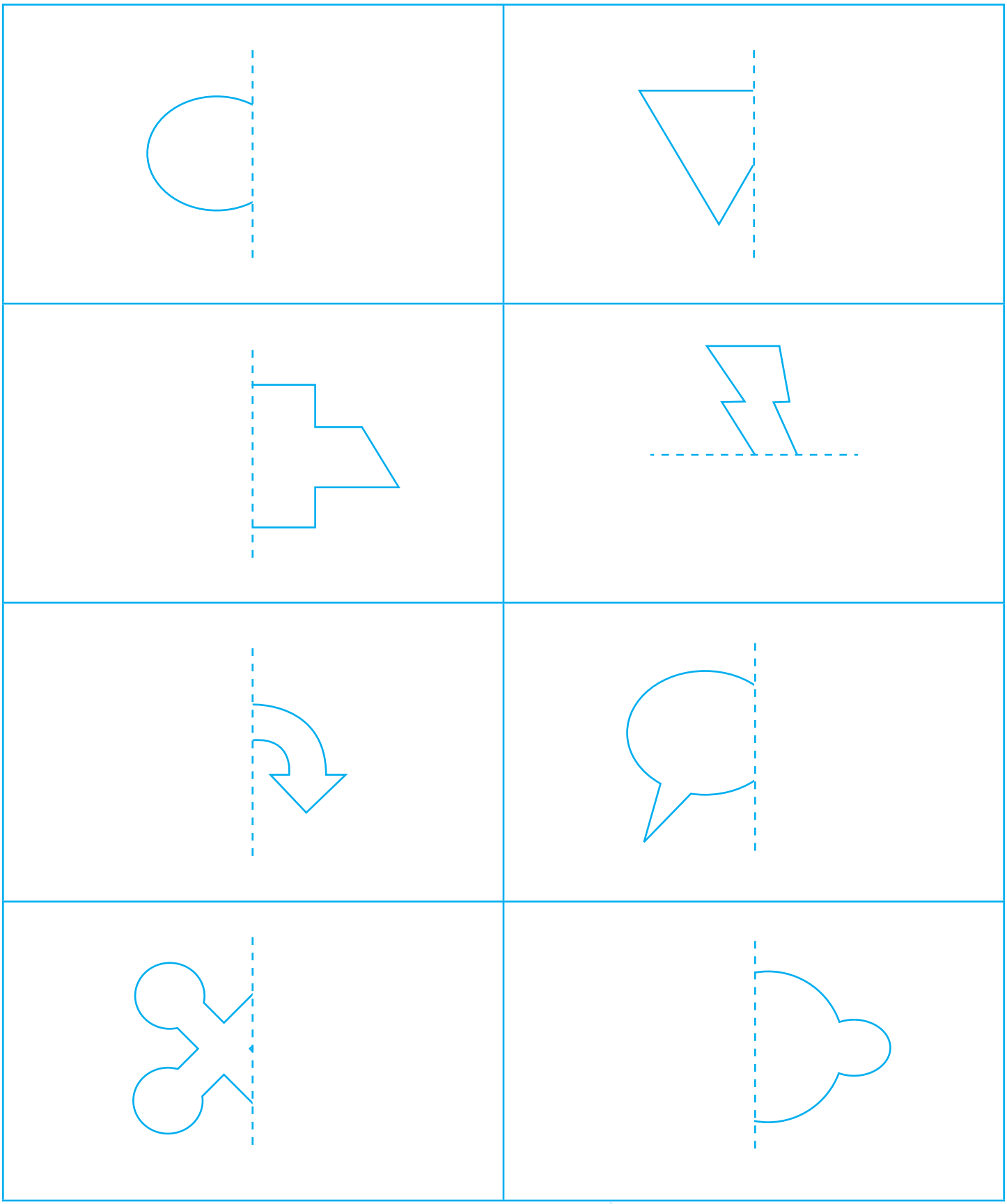

Draw the rest of the shape given the line of symmetry below.

Day 5

Watch the
Day 5 Lesson
hand2mind-link.com/M4W11D5

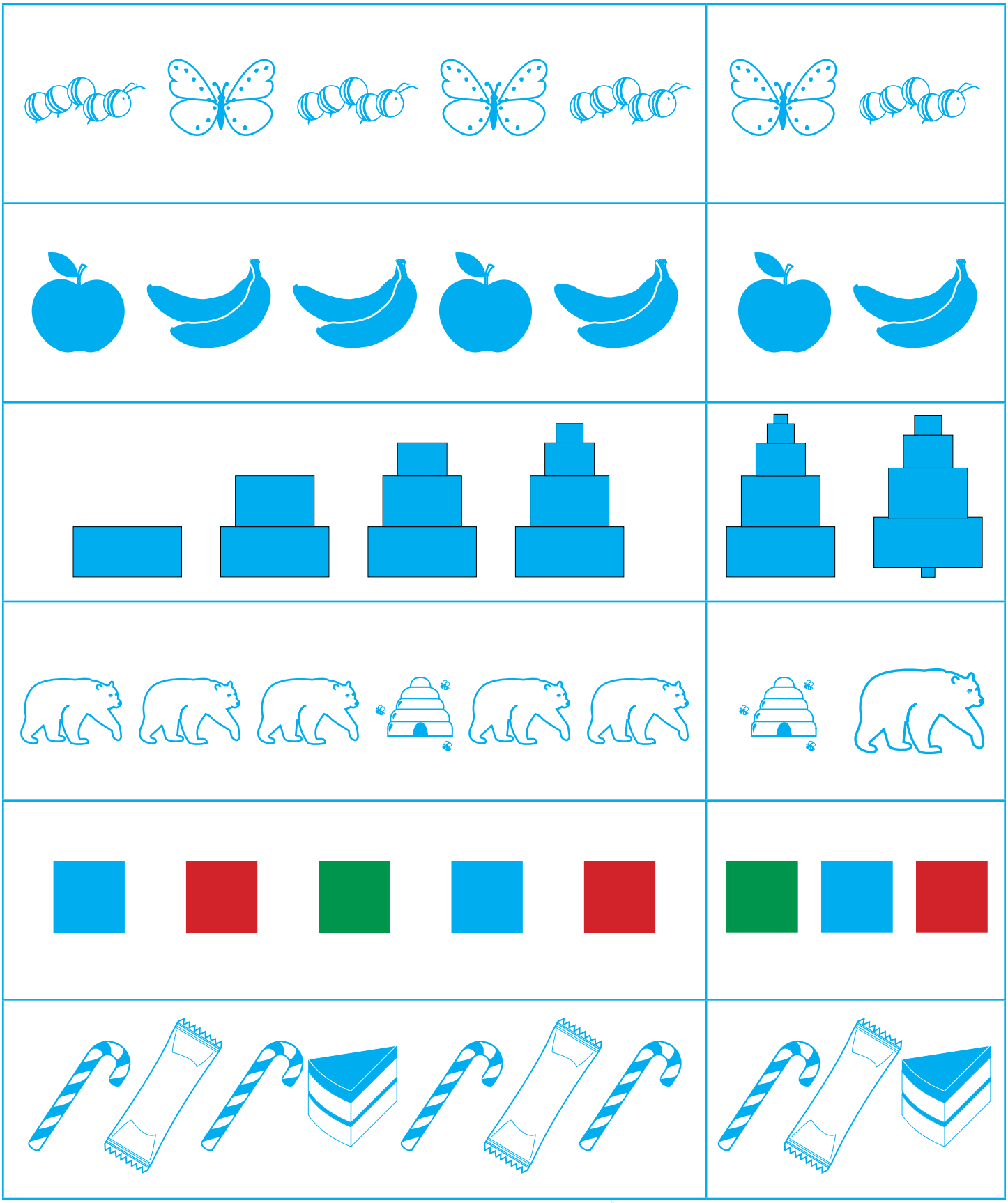

Circle the image that comes next in each repeating pattern.

Day 5 (continued)

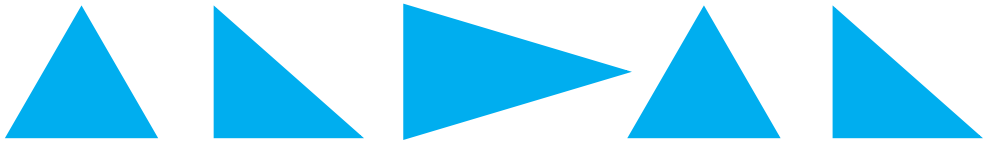

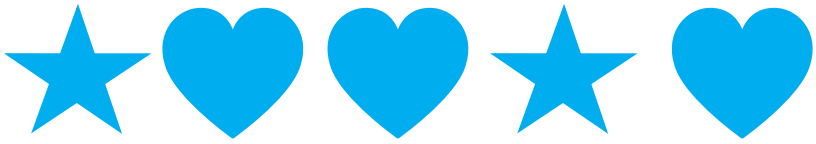

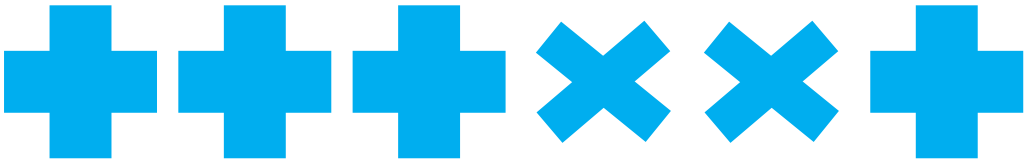

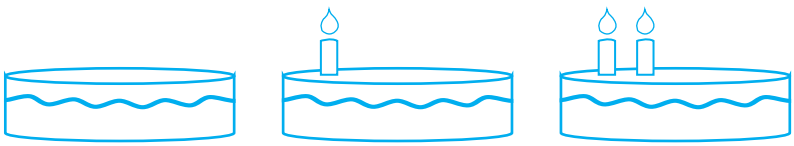

Draw the next 5 shapes in each pattern in the empty boxes.