Springtime Measurements

Read the question and circle the correct answer in each square.

Which one is longer ? 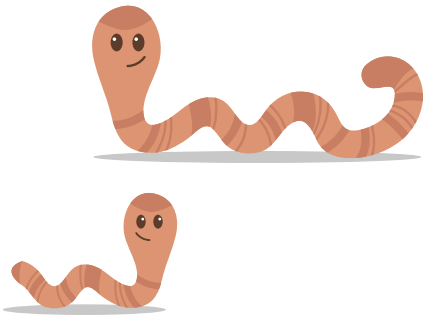	Which one is heavier ? 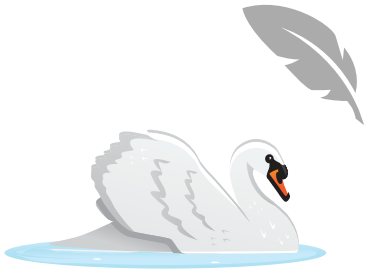	Which one is taller ? 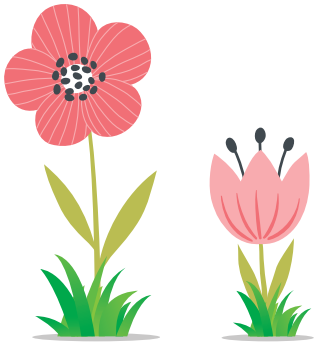
Which one is faster ? 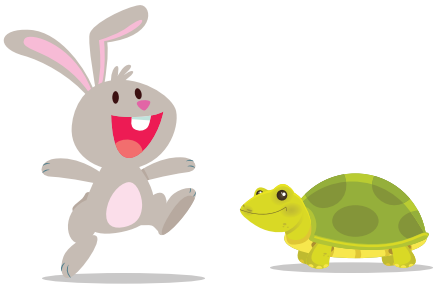	Which one is higher ? 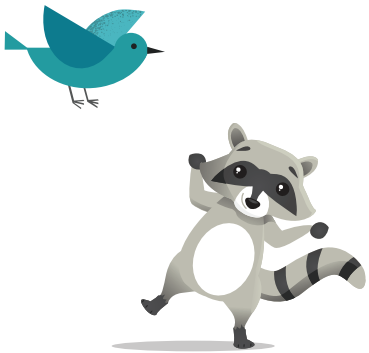	Which one is brighter ? 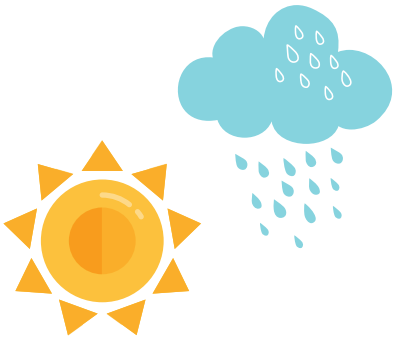
Which one is smaller ? 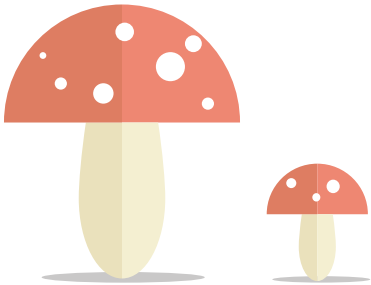	Which one is louder ? 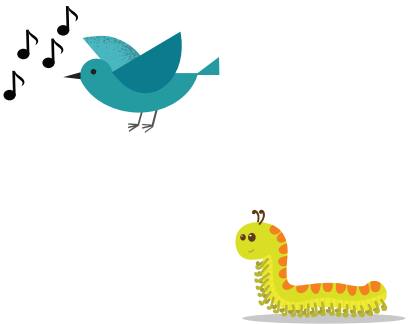	Which one is softer ? 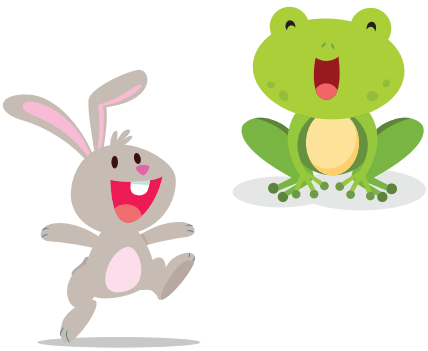

© Learning Resources, Inc.